Name: Date: Class:

Chapter 11: Commonwealth of Australia

Vocabulary: Know the Terms

Directions: Write the term on the line next to the definition or example that best matches the term.

Aborigines	nomadic	outback	territory	inland
indigenous	colonists	quota	monolith	autonomy

_____ 1. a required limit on a particular good or product

_____ 2. "native" or the people originally populating the area

_____ 3. land that is rural Australia, similar to the use of the phrase "out in the country"

_____ 4. a section of land that is controlled by the national government, not provincial

_____ 5. self-rule

_____ 6. native Australians who arrived on the continent 30,000-60,000 years ago

_____ 7. large exposed single piece of granite like Ayers Rock

_____ 8. moving from one place to another, typically following herds of animals

Directions: Write a sentence using each word in context.

9. constituency

_____

_____

10. Commonwealth Parliament

_____

_____

11. entrepreneur

_____

_____

Continued on next page.

© 2017 Clairmont Press, Inc. DO NOT DUPLICATE 1-800-874-8638

12. electorate

13. literacy

14. embargo

15. ANZUS security treaty

16. entrepreneur

17. tariff

18. Stolen Generations

© 2017 Clairmont Press, Inc. DO NOT DUPLICATE 1-800-874-8638

Name: Date: Class:

Section 1: The Geography of Australia

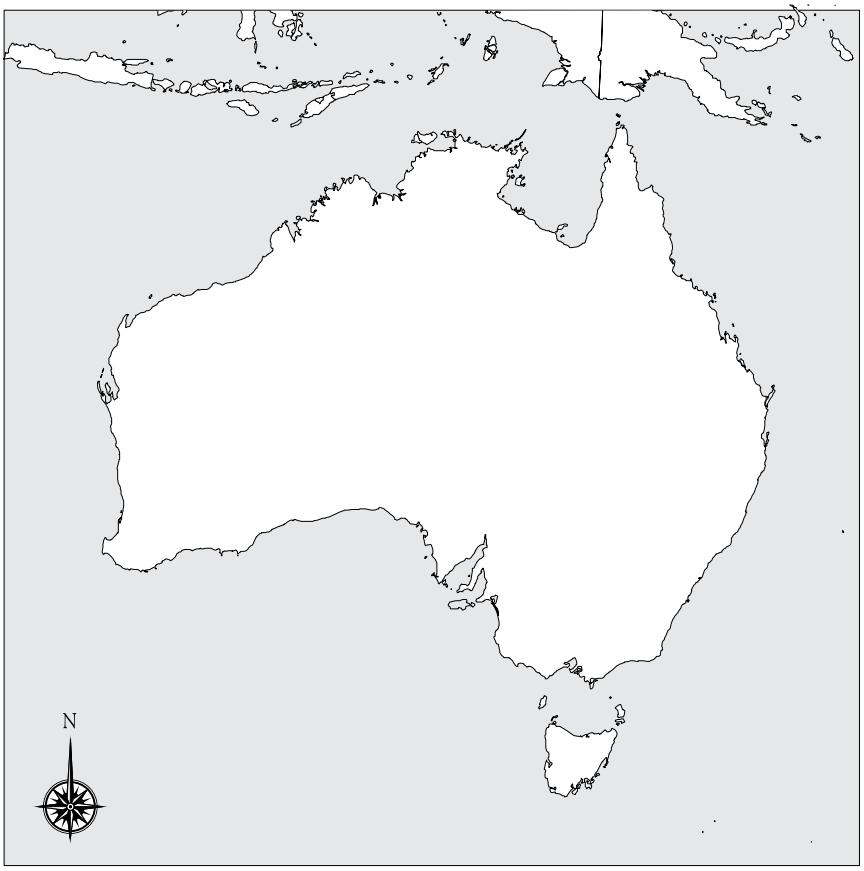

Directions: Label each of the following locations on the map below. Use your textbook or other reference material if needed.

Great Barrier Reef	Coral Sea	Uluru/Ayers Rock	Indian Ocean
Great Dividing Range	Pacific Ocean	Great Victoria Desert	

Directions: Write the letter of each place on the line next to the description that it best fits.

A. Great Barrier Reef B. Coral Sea C. Ayers Rock D. Great Victoria Desert

_____ 1. It is a part of the Pacific Ocean that is located off the northeastern coastline of Australia.

_____ 2. It is the largest stretch of coral reef on Earth.

_____ 3. Known as Uluru to the Australian Aborigines, it is located very near the geographic center of Australia.

_____ 4. It covers more than 160,000 square miles, dominating the region of southern Australia.

Continued on next page.

© 2017 Clairmont Press, Inc. DO NOT DUPLICATE 1-800-874-8638

Directions: Use the maps to answer the questions that follow.

Map 1

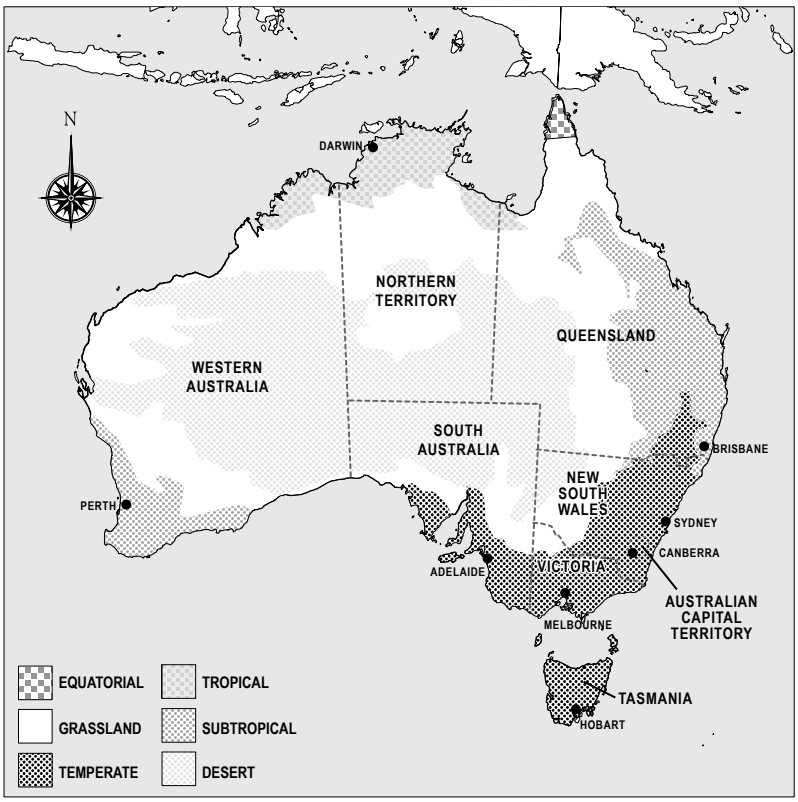

Map 2

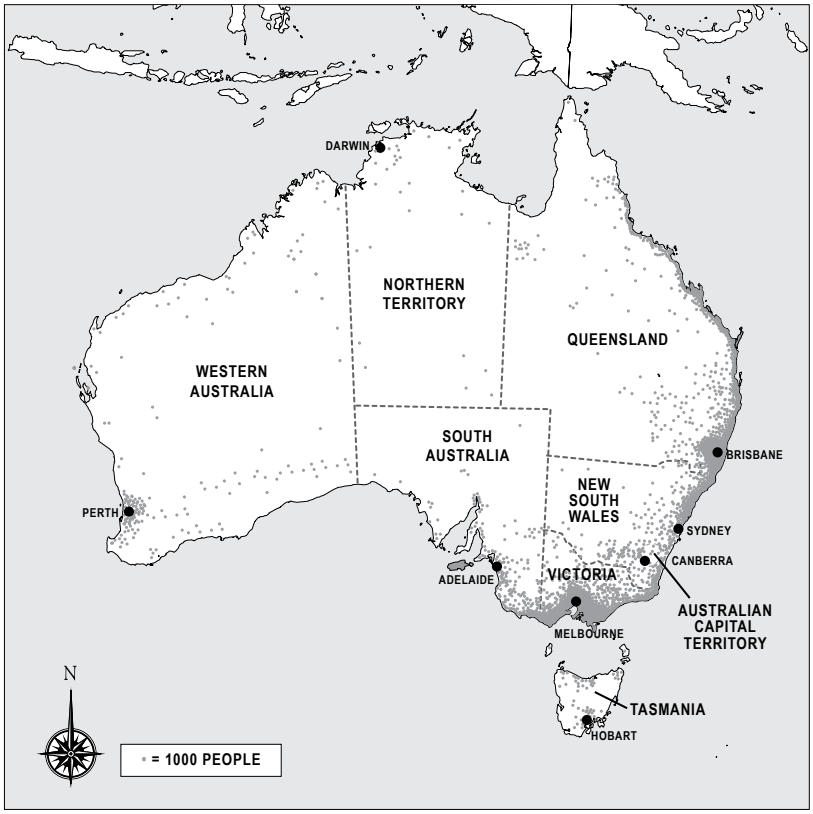

Continued on next page.

© 2017 Clairmont Press, Inc. DO NOT DUPLICATE 1-800-874-8638

Map 3

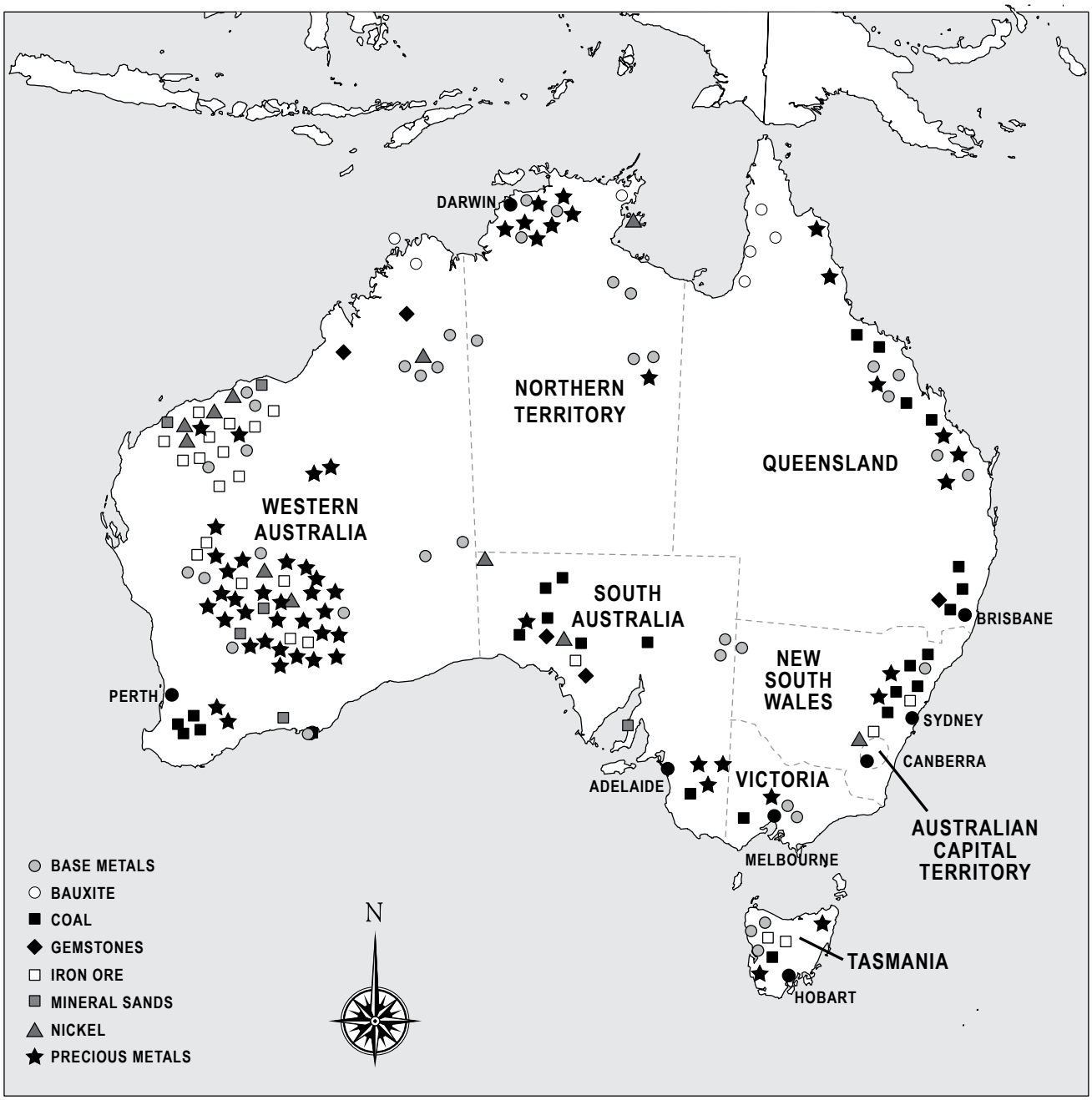

Continued on next page.

© 2017 Clairmont Press, Inc. DO NOT DUPLICATE 1-800-874-8638

1. What would be an appropriate title for Map 1? _____

2. What would be an appropriate title for Map 2? _____

3. What would be an appropriate title for Map 3? _____

4. What patterns do you notice in Maps 1 and 2?

_____

_____

5. What pattern do you notice in Map 3?

_____

_____

6. What other factors might affect where people choose to live in Australia?

_____

_____

_____

Directions: Write a paragraph to answer the question, "Where do people live in Australia?" Be sure to include information about how climate and natural resources affect where people live.

_____

_____

_____

_____

_____

_____

_____

_____

_____

_____

_____

© 2017 Clairmont Press, Inc. DO NOT DUPLICATE 1-800-874-8638

Name: Date: Class:

Section 2: People, Places, & Events

Directions: For each question, write the letter of the BEST response on the line beside each question.

_____ 1. Prior to the arrival of the Europeans, how long did Aborigines, the native people of Australia, live there?
a. 400 years
b. 4,000 years
c. 40,000 years
d. 4 million years

_____ 2. The arrival of Europeans to Australia started a migration from what country?
a. America
b. Britain
c. France
d. Germany

_____ 3. Which of the following best describes effects of colonization on the Aborigines?
a. a generally positive effect because they adopted Christianity
b. a generally positive effect because it introduced civilization to them
c. devastation because they were enslaved and sent to work in America
d. devastation because disease, conflict, and loss of lands killed many of them

_____ 4. Who is credited with "discovering" Australia for the Europeans?
a. Amerigo Vespucci
b. Ferdinand Magellan
c. James Cook
d. John Cabot

_____ 5. What type of British citizens were brought in to establish Australia?
a. military personnel
b. prisoners
c. royalty
d. slaves

_____ 6. Where were the first colonial settlements in Australia founded?
a. Northeastern coast along the Pacific Ocean
b. Southwestern coast along the Southern Ocean
c. Southeastern coast along the Pacific Ocean
d. Western coasts along the Indian Ocean

Continued on next page.

© 2017 Clairmont Press, Inc. DO NOT DUPLICATE 1-800-874-8638

Directions: Read the selection "The First Voyage" by the New South Wales State Library and answer the questions that go along with the selection.

The First Voyage

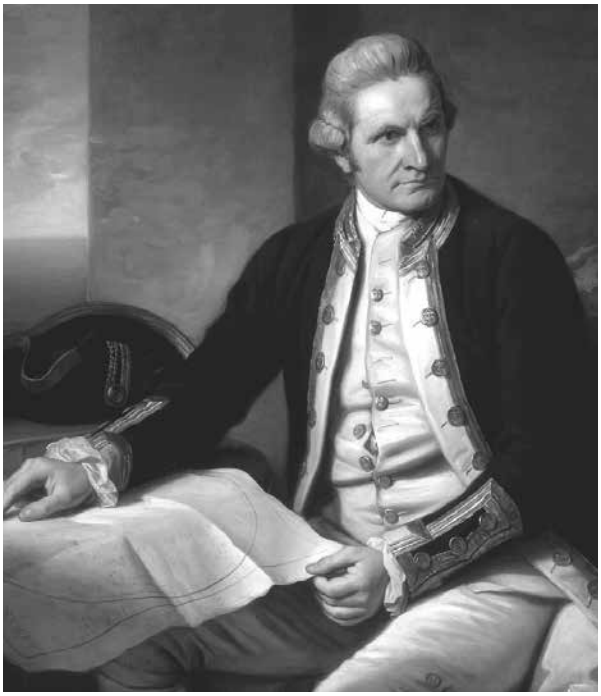

It was Britain's greatest voyage of ocean exploration, mounted by the Admiralty and the Royal Society and forty-year-old Captain James Cook was entrusted with its leadership.

On 25 August 1768, three months after taking command of the *HM Bark Endeavour*, he led the ship out of Plymouth Harbour. His destination was Tahiti, to establish an observatory at Tahiti to record the transit of Venus, when that planet passed between the earth and the sun, on 3 June 1769. Cook's unspoken mission was to find the 'great south land' and claim it for Britain.

Following the observation of the Transit of Venus, Cook headed south. After sailing up the west coast of New Zealand, proving that it did not form part of a large southern continent, as Dutch explorer Abel Tasman had proposed, Cook sailed west and reached the southern coast of New South Wales in April 1770. He then sailed north, charting the eastern coastline of Australia.

During the voyage, Cook kept a journal describing his discoveries and experiences, sending copies of his log back to the Admiralty, as requested by them, at various ports as a means of reporting on the expedition's progress. His account makes for fascinating reading.

On 22 August 1770, Captain Cook fulfilled his secret mission and claimed the land for Great Britain at Possession Island. Such was the mythic power of the legendary Great South Land that even after Cook's voyage, people continued to speculate how big the land was and how far it extended to the south.

7. When did Captain James Cook begin his endeavor?

_____

8. What did Captain Cook prove was not a larger continent? Who had proposed it was?

_____

_____

9. When did Captain Cook actually claim the land for Great Britain? Where was he located?

_____

_____

10. Why do you believe Captain Cook was instructed to keep a detailed account of his journey?

_____

_____

© 2017 Clairmont Press, Inc. DO NOT DUPLICATE 1-800-874-8638

Name: Date: Class:

Section 3: Facts About Australia's Government

Directions: Write two facts for each of the descriptions of the government of Australia.

Type of Government	Form of Leadership	Type of Legislature	Citizen Participation
Fact 1:	Fact 1:	Fact 1:	Fact 1:
Fact 2:	Fact 2:	Fact 2:	Fact 2:

Directions: For each question, write the letter of the BEST response on the line beside each question.

_____ 1. Which of the following best describes the authority of the constitutional monarch of Australia?
- a. The constitutional monarch is not a part of the government.
- b. The constitutional monarch's role is largely symbolic and limited by the constitution.
- c. The constitutional monarch's role is equal to that of the prime minister and the parliament.
- d. None of the above are correct.

_____ 2. Which of the following best describes the practice of compulsory voting in Australia?
- a. Citizens do not have to vote.
- b. Citizens of all ages are allowed to vote.
- c. Citizens must vote unless there is a good reason, such as illness.
- d. Citizens must vote and there is no reason accepted why they should not.

_____ 3. What is the formal name of Australia's parliament?
- a. Commonwealth Parliament
- b. Congress of Australia
- c. Republic of Australia
- d. Senate of Australia

_____ 4. What country did Australia base its type of legislature upon?
- a. Brazil
- b. China
- c. Great Britain
- d. United States

Continued on next page.

© 2017 Clairmont Press, Inc. DO NOT DUPLICATE 1-800-874-8638

Directions: Write two paragraphs responding to the following prompt, making sure to provide evidence from the text to support your details.

The government of Australia is not unlike that of the United States and Great Britain. The citizens of Australia enjoy great freedoms and responsibilities.

- Describe the form of leadership and the roles of the head of government and that of the head of state.
- Describe the importance of voting in Australia and the role of compulsory voting laws.

© 2017 Clairmont Press, Inc. DO NOT DUPLICATE 1-800-874-8638

Name: Date: Class:

Section 4: Economic Systems

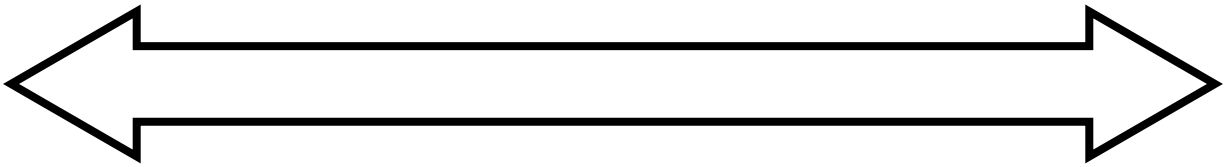

Directions: Label the economic continuum below with Command, Market, and Mixed. Next, label the following countries where they belong: Australia, Canada, United Kingdom, and the United States.

The Economic Continuum

Directions: Define the economic system and provide an example of each system that is found in Australia.

Economic System	Description	Example in Australia
Traditional Economy		
Command Economy		
Market Economy		

Directions: Write the term that best matches the example.

quota exchange embargo tariff

_____ 1. The Australian government puts an import tax on cars produced in Japan.

_____ 2. The Australian government joins other nations to prohibit trade with North Korea.

_____ 3. The Australian government limits the number of tractors imported from the United States.

Continued on next page.

© 2017 Clairmont Press, Inc. DO NOT DUPLICATE 1-800-874-8638

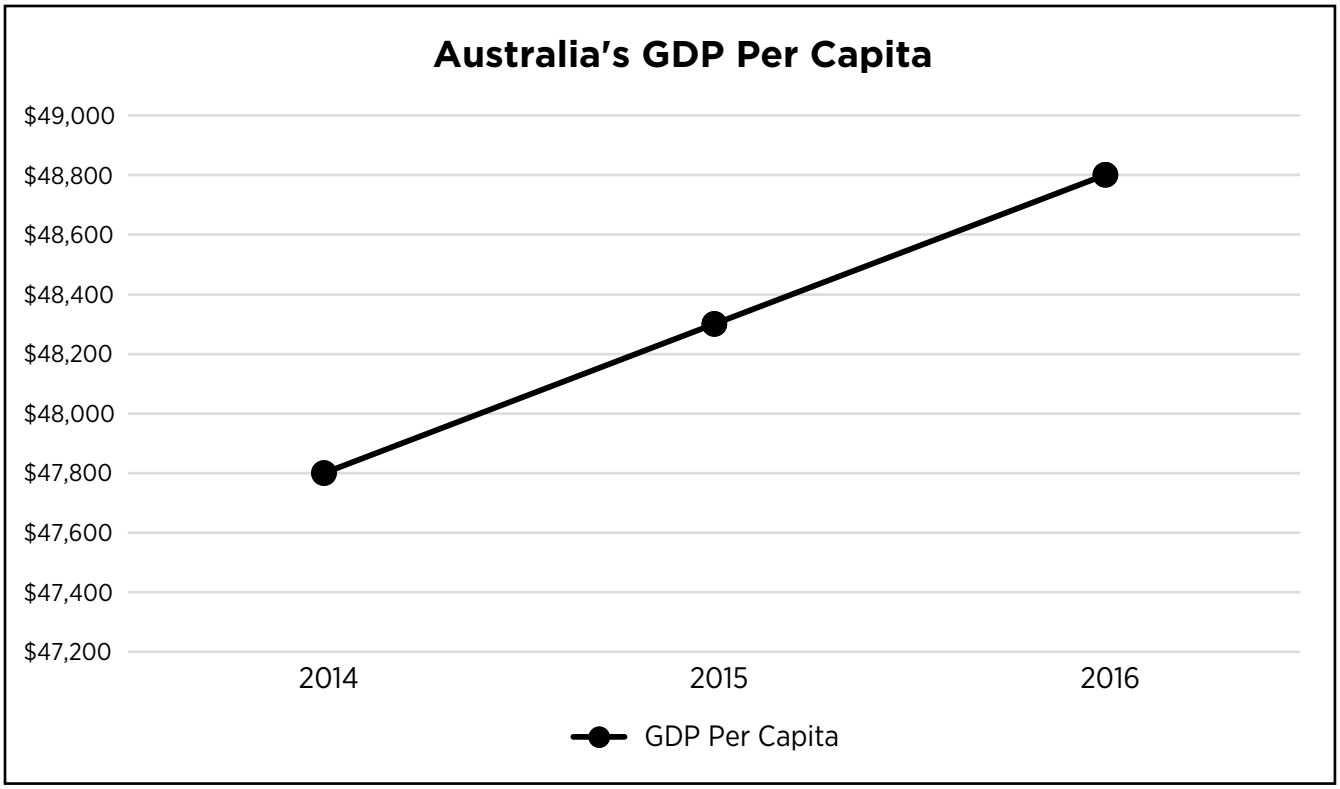

Directions: Use the graph to answer the questions below.

1. What was Australia's GDP per capita in 2015? _____

2. What is the general trend of the GDP per capita in Australia?

_____

_____

3. What was the difference in GDP per capita between 2014 and 2016?

_____

_____

4. Why is GDP per capita such an important measurement?

_____

_____

_____

© 2017 Clairmont Press, Inc. DO NOT DUPLICATE 1-800-874-8638

Name: Date: Class:

CASE STUDY

Case Study: The Great Barrier Reef

The Great Barrier Reef is one of the seven natural wonders of the world. Located off of Australia's Coral Sea coast, it can be viewed from space. The Great Barrier Reef is the world's largest coral reef, and a world-famous diving spot. The Great Barrier Reef is protected by the Great Barrier Reef Marine Park; this limits human impact from activities such as fishing and tourism.

Directions: Use the web links below to complete the graphic organizer on the Great Barrier Reef. Then, use the information to complete the activity on the next page.

Link 1: The Great Barrier Reef - **https://goo.gl/MRXct3**
Link 2: National Geographic Great Barrier Reef - **https://goo.gl/HqskpM**
Link 3: United Nations Great Barrier Reef - **https://goo.gl/h9YgxL**

Physical Description	
Marine Life	
Environmental Concerns	
Other Facts	

Continued on next page.

© 2017 Clairmont Press, Inc. DO NOT DUPLICATE 1-800-874-8638

Directions: Australians are very concerned with preserving the Great Barrier Reef. In the space below, sketch a flyer that promotes the preservation of the Great Barrier Reef. Use information from your web research to educate viewers about the importance of the reef.

© 2017 Clairmont Press, Inc. DO NOT DUPLICATE 1-800-874-8638

Name: Date: Class:

Chapter 11: Commonwealth of Australia

Quick Review

Directions: For each question, write the letter of the BEST response on the line beside each question.

Use the map to complete the next four items.

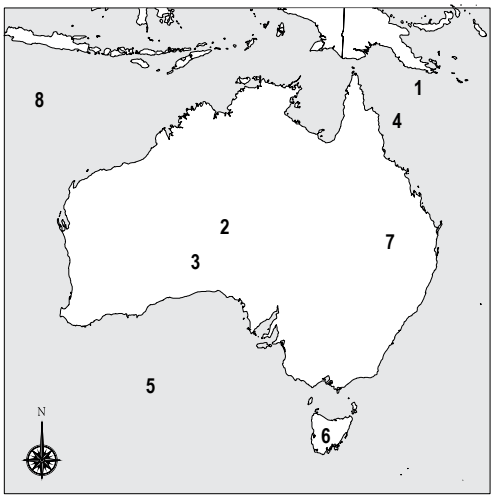

_____ 1. What physical feature is located near the number 3?
a. Coral Sea
b. Great Barrier Reef
c. Great Victoria Desert
d. Tasmania

_____ 2. What physical feature is located near the number 4?
a. Ayers Rock
b. Coral Sea
c. Great Barrier Reef
d. Great Victoria Desert

_____ 3. What marks the Coral Sea?
a. number 1
b. number 5
c. number 6
d. number 8

_____ 4. What marks Ayers Rock?
a. number 2
b. number 6
c. number 7
d. number 9

_____ 5. What makes the southeastern coast an attractive place for Australians to live?
a. the climate of a tropical rain forest
b. lack of humidity and low temperatures
c. wet, cool winters, and dry, hot summers
d. mild summers, cool winters, and moderate rainfall

_____ 6. Australia's nearby location and rich natural resources make it a valuable trading partner for which country?
a. China
b. France
c. United Kingdom
d. United States

_____ 7. Which are part of Australian culture because of settlement by the British?
a. English and Islam
b. Portuguese and Islam
c. English and Christianity
d. Portuguese and Christianity

Continued on next page.

© 2017 Clairmont Press, Inc. DO NOT DUPLICATE 1-800-874-8638

_____ 8. Which is often an effect of a low literacy rate on the population of a country?
a. greater wealth
b. longer life expectancy
c. lower standard of living
d. ability to compete better in a global economy

_____ 9. Which describes the government of Australia?
a. federal
b. unitary
c. confederate
d. unitary confederate

_____ 10. Which explains why Australia has a monarch but is not an autocracy?
a. The monarch's role is limited as head of state, not head of government.
b. The monarch chooses the prime minister who is then elected by the people.
c. Voters select the monarch who rules with absolute power for only five years.
d. The governor-general rules in place of the monarch due to the size of the empire.

_____ 11. In Australia's government, who elects the prime minister?
a. citizens
b. governor-general
c. members of parliament
d. the monarch

_____ 12. Which of the following are Australian citizens allowed to vote for in elections?
a. governor-general
b. members of parliament
c. monarch
d. prime minister

_____ 13. Which describes the economic system of the Aborigines?
a. command
b. market
c. mixed
d. traditional

_____ 14. Which economic systems' features blend to make a "mixed" economy?
a. command and market
b. market and traditional
c. traditional and command
d. command, traditional, and market

_____ 15. Which describes Australia's economic system?
a. There are few rules for business, and laws are not always enforced.
b. Laws are not always enforced, and businesses have many rules to follow.
c. There are few rules for business, and good laws protect property owners.
d. Laws are enforced but judges are easily bribed; the government controls all key businesses.

Continued on next page.

© 2017 Clairmont Press, Inc. DO NOT DUPLICATE 1-800-874-8638

_____ 16. When Australia refused to sell weapons to Yugoslavia, it hoped to help stop the fighting there. This is an example of which trade barrier?
a. embargo
b. exchange
c. quota
d. tariff

_____ 17. An American who wanted to buy goods in Australia would need to trade US dollars for which currency?
a. Australian dollars
b. euros
c. English pounds
d. yen

_____ 18. Which is a major natural resource exported from Australia?
a. fertile soil
b. minerals
c. timber
d. water

_____ 19. Which is a reason entrepreneurs like Australia?
a. Workers have low skills.
b. Courts protect property rights.
c. There is little money to invest.
d. There are many rules from the government.

_____ 20. Which group formed a large part of Australia's first colonists?
a. army officers
b. French fur traders
c. prisoners
d. Puritans

_____ 21. What was the greatest threat to Aborigines after European settlers arrived?
a. abandoned mines
b. diseases
c. guns
d. strange animals

© 2017 Clairmont Press, Inc. DO NOT DUPLICATE 1-800-874-8638