Name: Date: Class:

Section 4: China's GDP and Economy

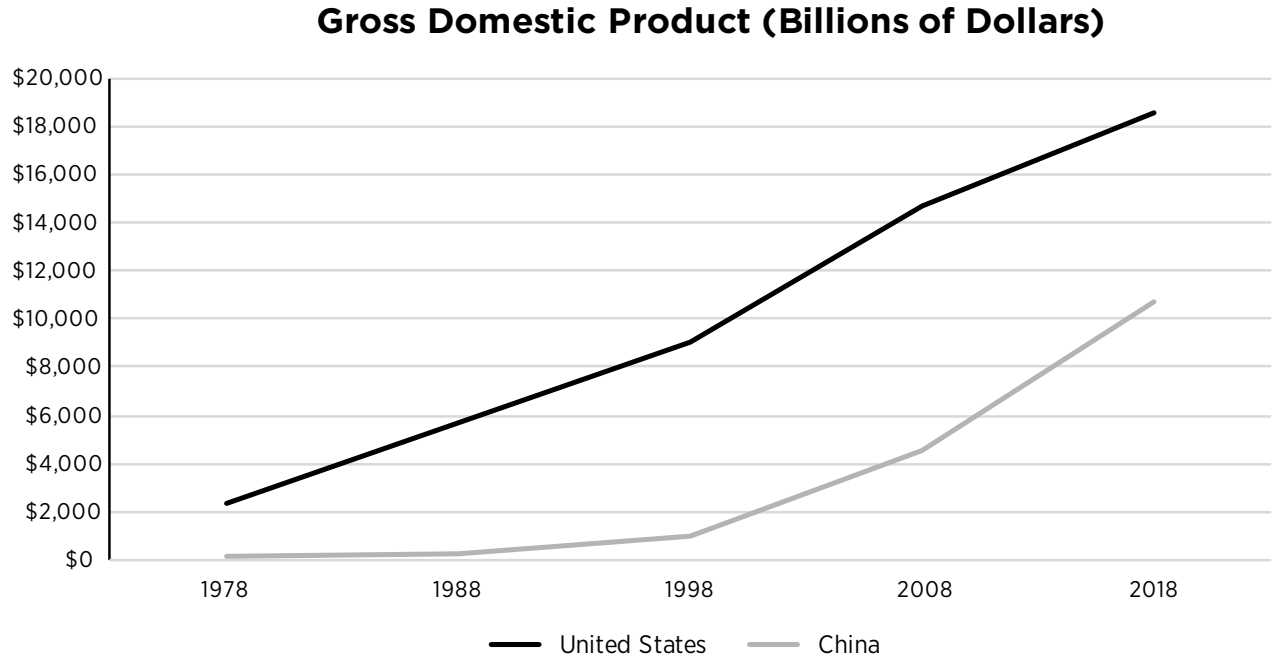

Directions: Use the line graph to answer the questions.

1. In which year did China's GDP begin to grow and close the gap with the United States? _____

2. What was the GDP of the United States in 2016? _____ China in 2016? _____

3. How would you describe China's GDP from 1978 thru 1988?

_____

_____

4. How much more was the United States' GDP than that of China in 2008?

_____

5. What decade would you consider the greatest for growth for China? _____

Continued on next page.

© 2017 Clairmont Press, Inc. DO NOT DUPLICATE 1-800-874-8638

Economic Systems in Asia

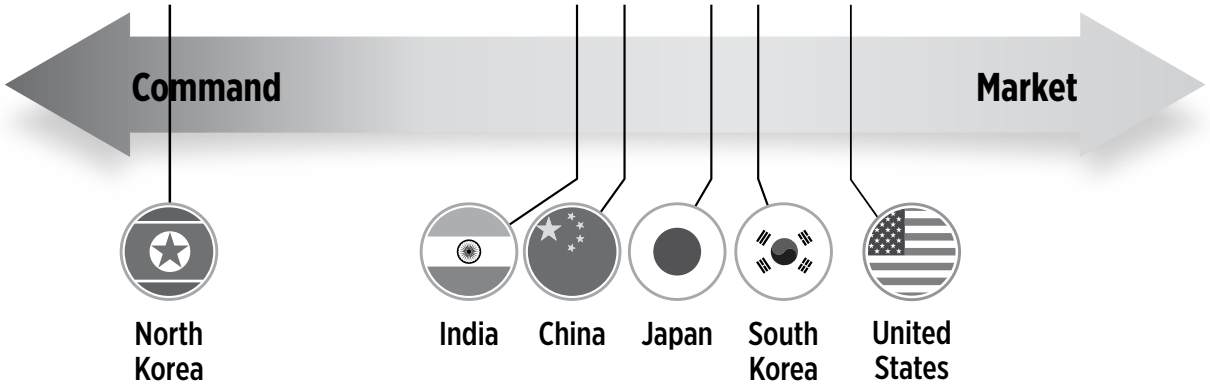

Directions: Use the economic continuum to answer the questions below.

1. Why might China be located more to the left than the United States on the continuum?

2. What does the chart suggest about the economic systems of Asia versus that of the United States?

3. What actions could China take that would move it to the right on the continuum?

4. What actions could China take that would move it to the left on the continuum?

Directions: Write one or two complete sentences summarizing the economic system of China.

© 2017 Clairmont Press, Inc. DO NOT DUPLICATE 1-800-874-8638